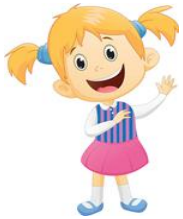

Voorwerpe

Kan jy die volgedne 3D voowerpe se eienskappe onthou?

3D voorwerp:	Naam:	Plat of geboë rand:	2D vorms: (Teken die vorms)
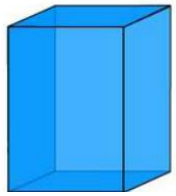			
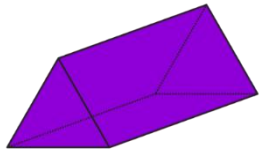			
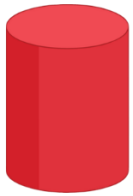			
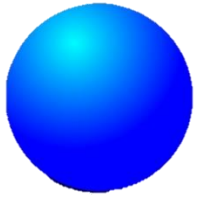			

3D voorwerpe · memorandum

3D voorwerp:	Naam:	Plat of geboë rand:	2D vorm
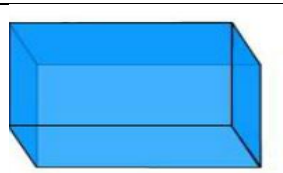	Reghoekige prisma	Plat	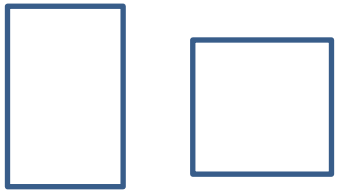
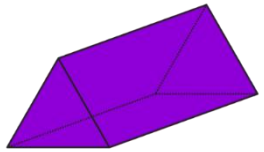	Driehoekige prisma	Plat	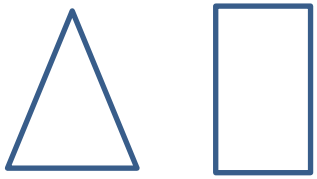
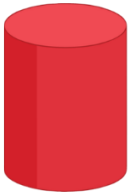	Silinder	Plat en geboë	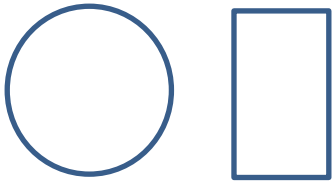
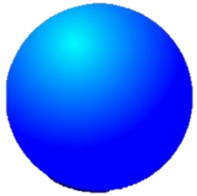	Sfeer	Geboë	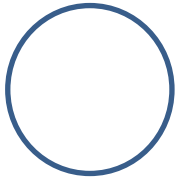